Write the name of the vehicle that matches the grid coordinates.

EyeCard
Hands on learning for a digital age

	A	B	C	D	E	F
1	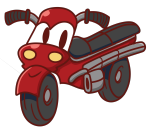					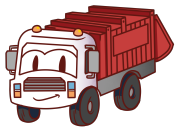
2		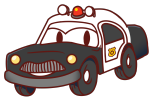	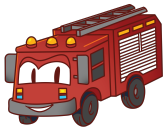		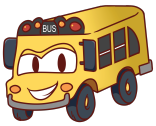	
3		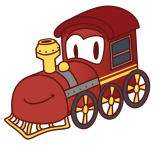				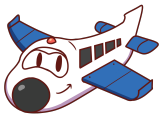
4	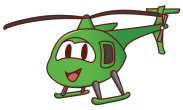			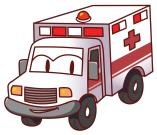		
5		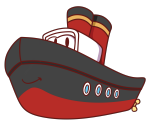				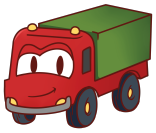
6	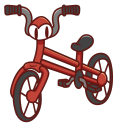				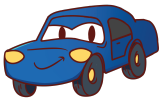	

Write the vehicle you see in the coordinates.

A1 _____

F1 _____

B2 _____

C2 _____

E2 _____

B3 _____

F3 _____

A4 _____

D4 _____

B5 _____

F5 _____

A6 _____

E6 _____